OPERACIONES DE SUMA HASTA 12 HOJA 2

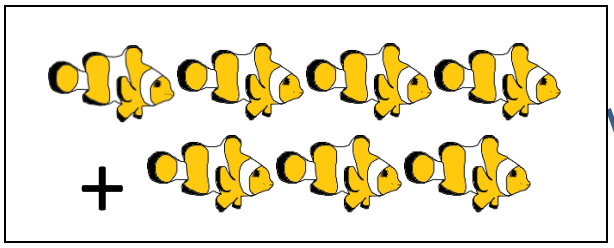

Dibuja líneas para unir la imagen de la suma con la suma y la respuesta.

6 + 5	=6
4 + 3	=7
6 + 6	=9
2 + 4	=11
5 + 4	=12

Copyright © MathCenter 2020

OPERACIONES DE SUMA HASTA 12 HOJA 2 RESPUESTAS

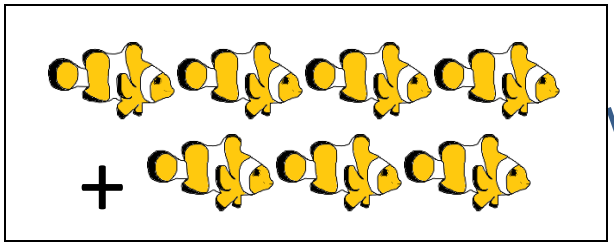

6 + 5	=6
4 + 3	=7
6 + 6	=9
2 + 4	=11
5 + 4	=12

Copyright © MathCenter 2020