CONTANDO HASTA 5 - HOJA 10 - RESPUESTAS

Cuenta cuántos círculos hay en cada marco de 5.

1) 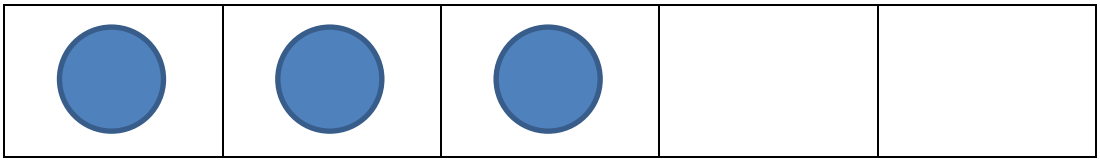 3

2) 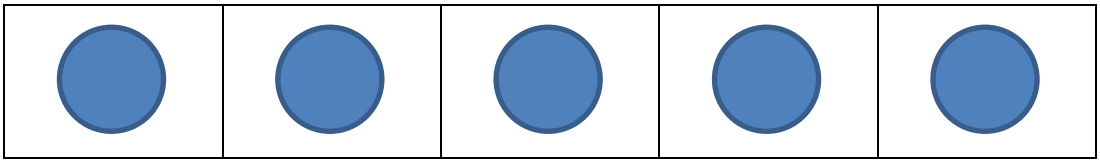 5

3) 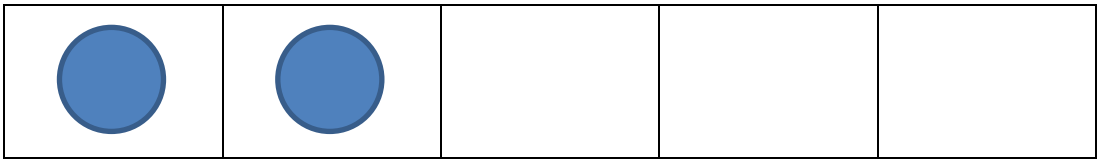 2

4) 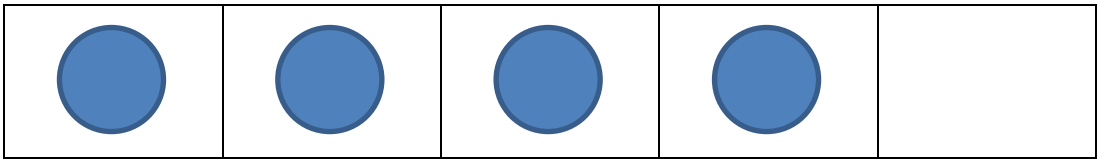 4

5) 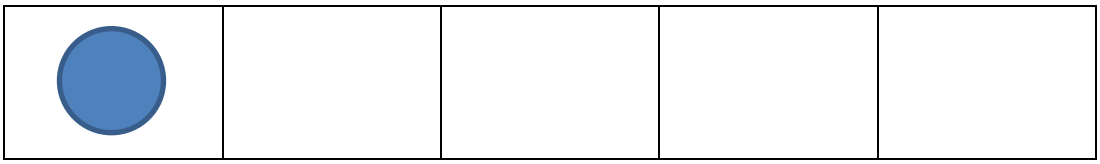 1

6) 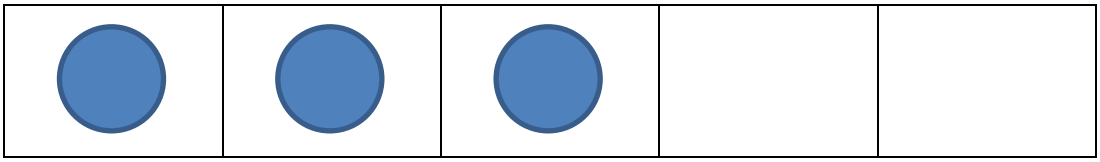 3

7) 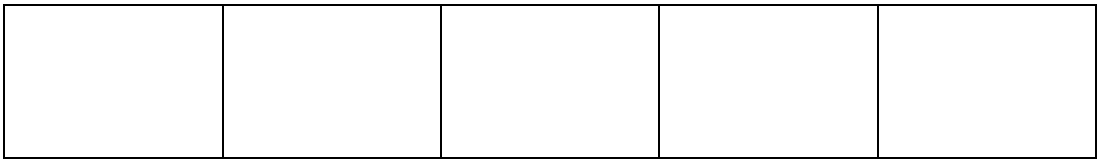 0

8) 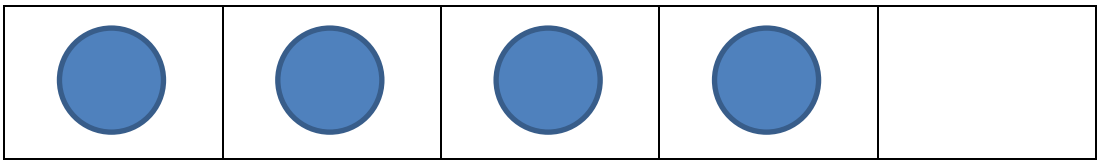 4

Copyright © MathCenter 2020