# CONTANDO HASTA 5 - HOJA 10

Cuenta cuántos círculos hay en cada marco de 5.

1) 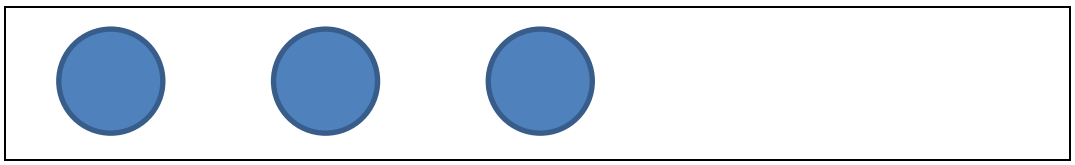

2) 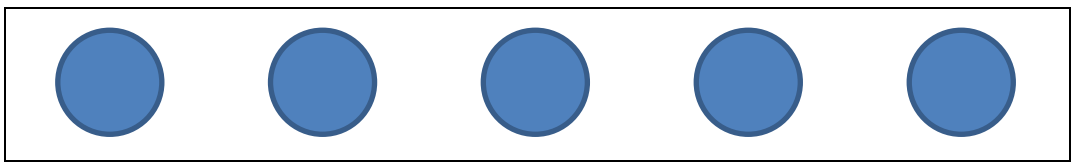

3) 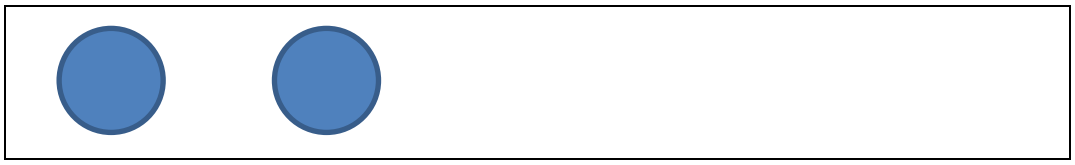

4) 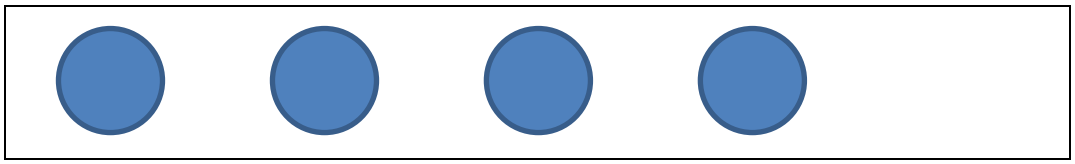

5) 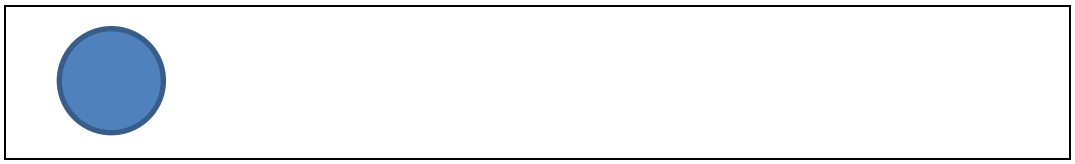

6) 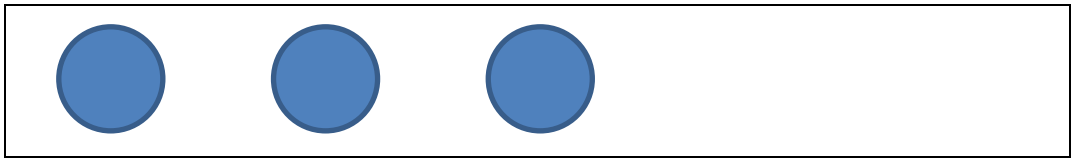

7) 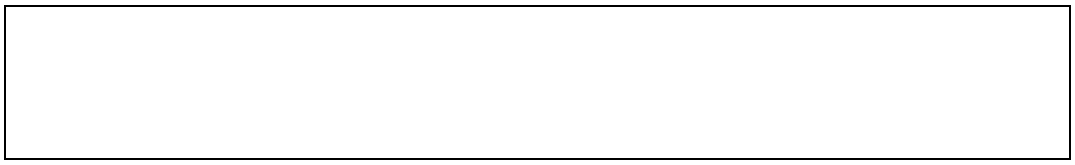

8) 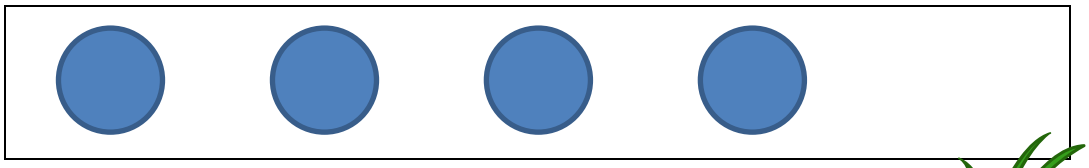



Copyright © MathCenter 2020