CLASIFICA TRIÁNGULOS 1

Clasifica estos triángulos marcando las casillas correspondientes. ¡Triángulos no a escala!

TRIÁNGULO	EQUILÁTERO	ISÓSCELES	ESCALENO	RECTO	AGUDO	OBTUSO
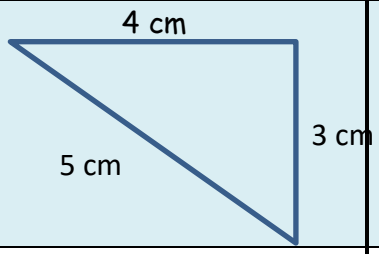						
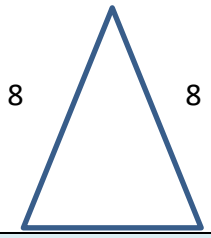						
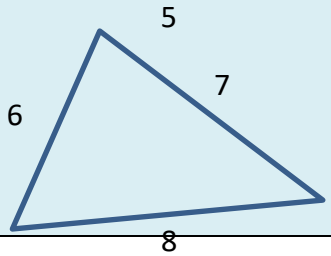						
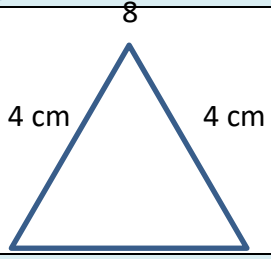						
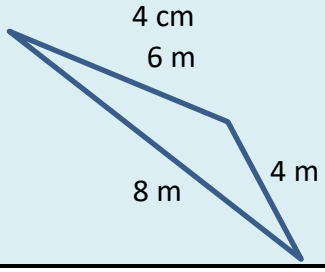						

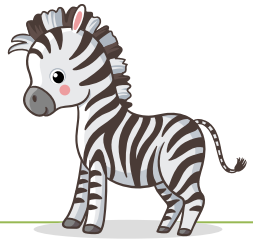

Copyright © MathCenter 2020

CLASIFICA TRIÁNGULOS 1 - RESPUESTAS

Clasifica estos triángulos marcando las casillas correspondientes.

TRIÁNGULO	EQUILÁTERO	ISÓSCELES	ESCALENO	RECTO	AGUDO	OBTUSO
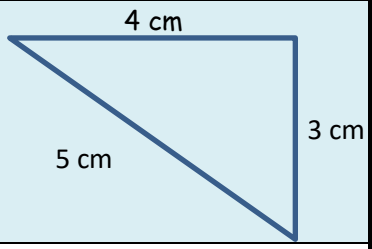			✓	✓		
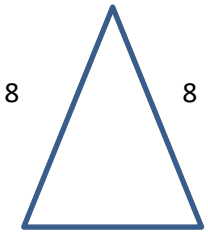		✓			✓	
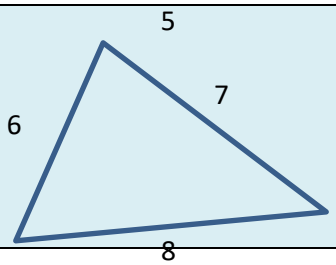			✓		✓	
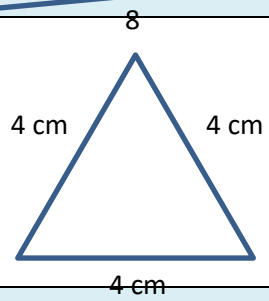	✓	(✓)*			✓	
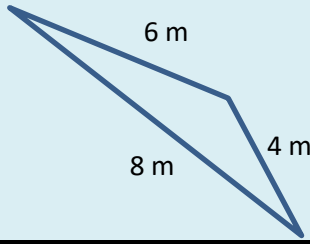			✓			✓

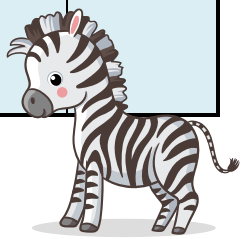

La definición de un triángulo isósceles varía en cuanto a si tiene exactamente dos lados iguales, ¡o al menos dos lados iguales!

Copyright © MathCenter 2020