SOMBREA LOS TRIÁNGULOS - HOJA 1

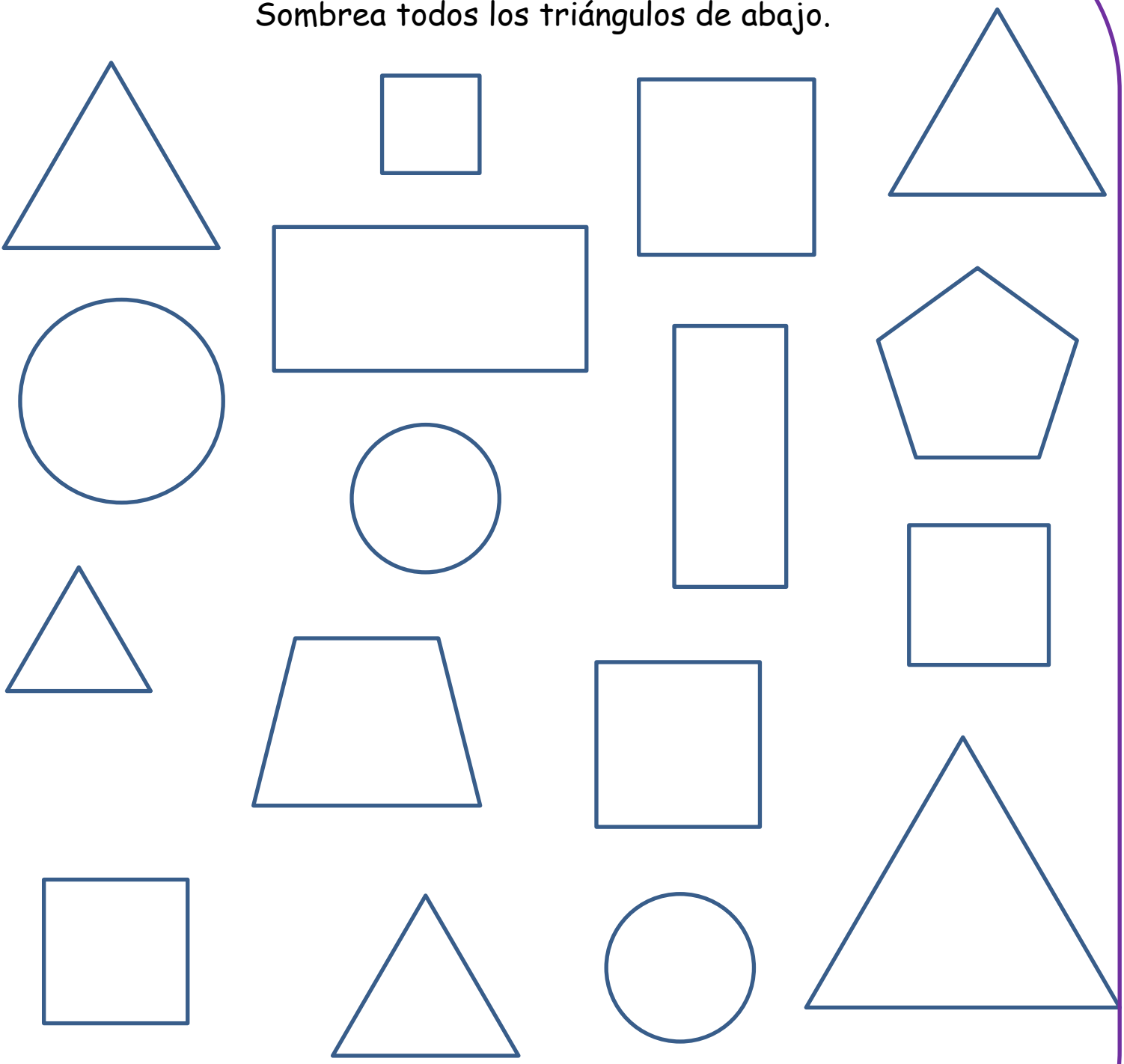

Sombrea todos los triángulos de abajo.

¿Cuántos triángulos puedes contar? _____

Copyright © MathCenter 2020

SOMBREA LOS TRIÁNGULOS - HOJA 1 - RESPUESTAS

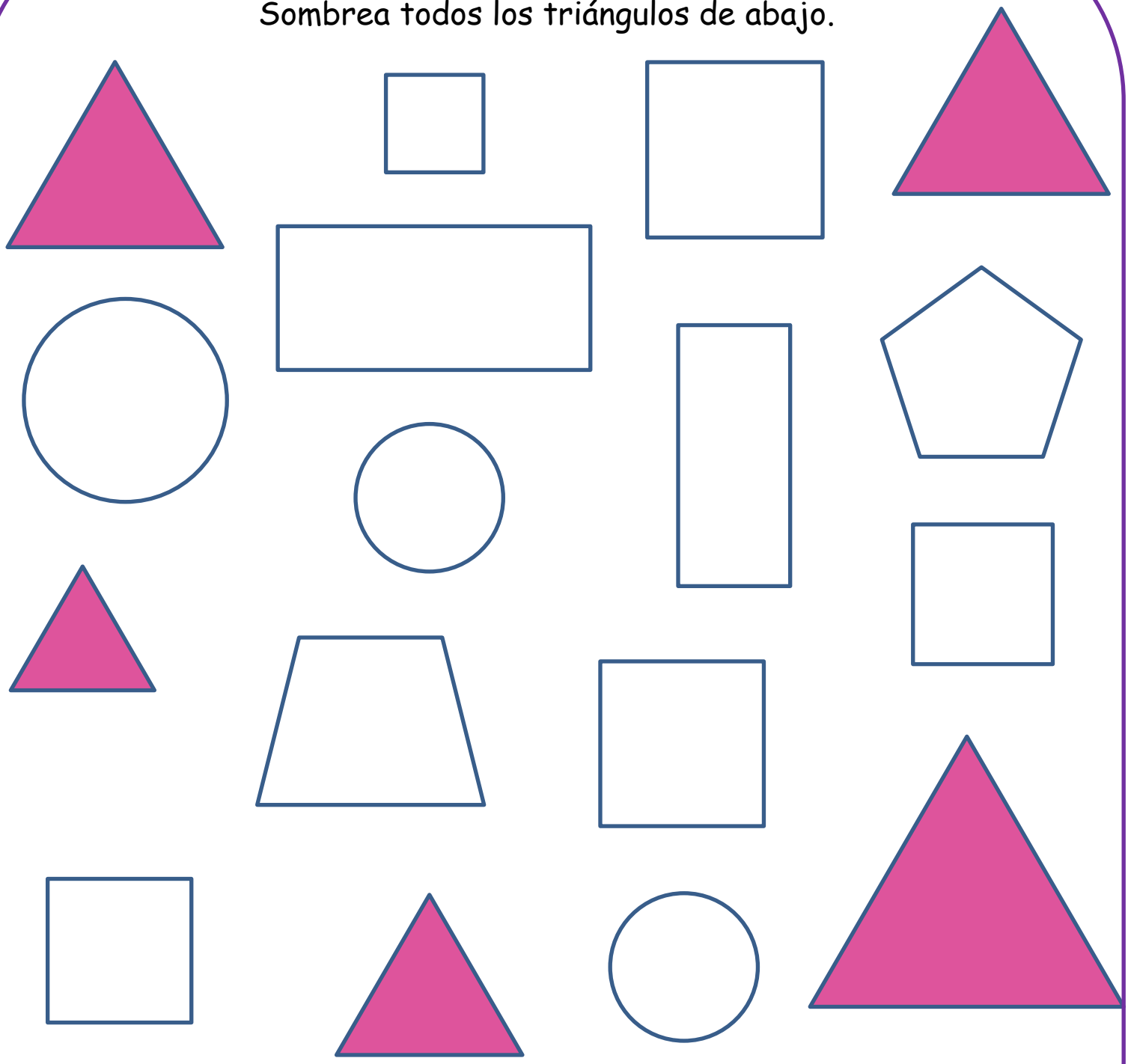

Sombrea todos los triángulos de abajo.

¿Cuántos triángulos puedes contar? 5

Copyright © MathCenter 2020