TABLA DEL 6 - SALAMANDRA- HOJA 2 (x y ÷)

RESPUESTAS

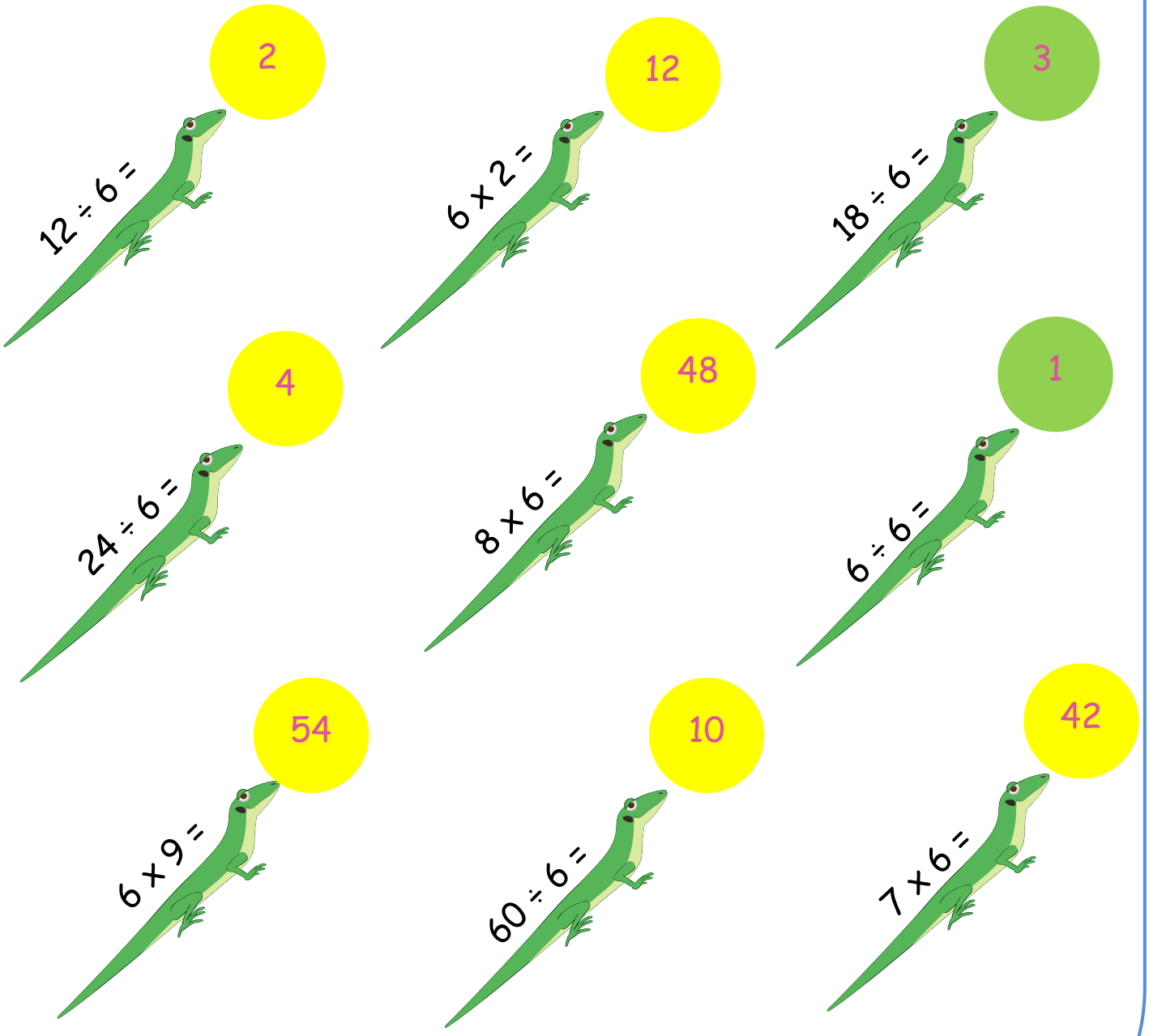

Escribe las respuestas a cada multiplicación o división en la bola de Sally Salamander.

Colorea las respuestas impares en verde y las respuestas pares en amarillo.

MathCenter
Free Math for Everyone

Visit us at www.math-center.org

Copyright © MathCenter 2020